My Little Book of Story Problems!

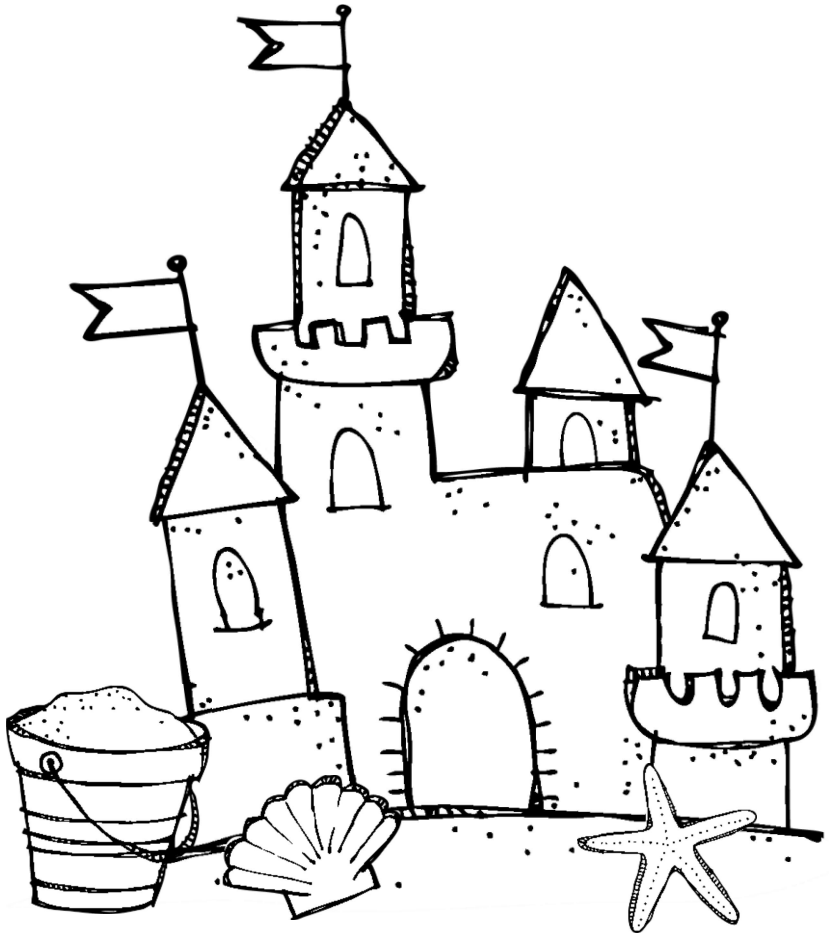

By: _____

My Little Book of Story Problems!

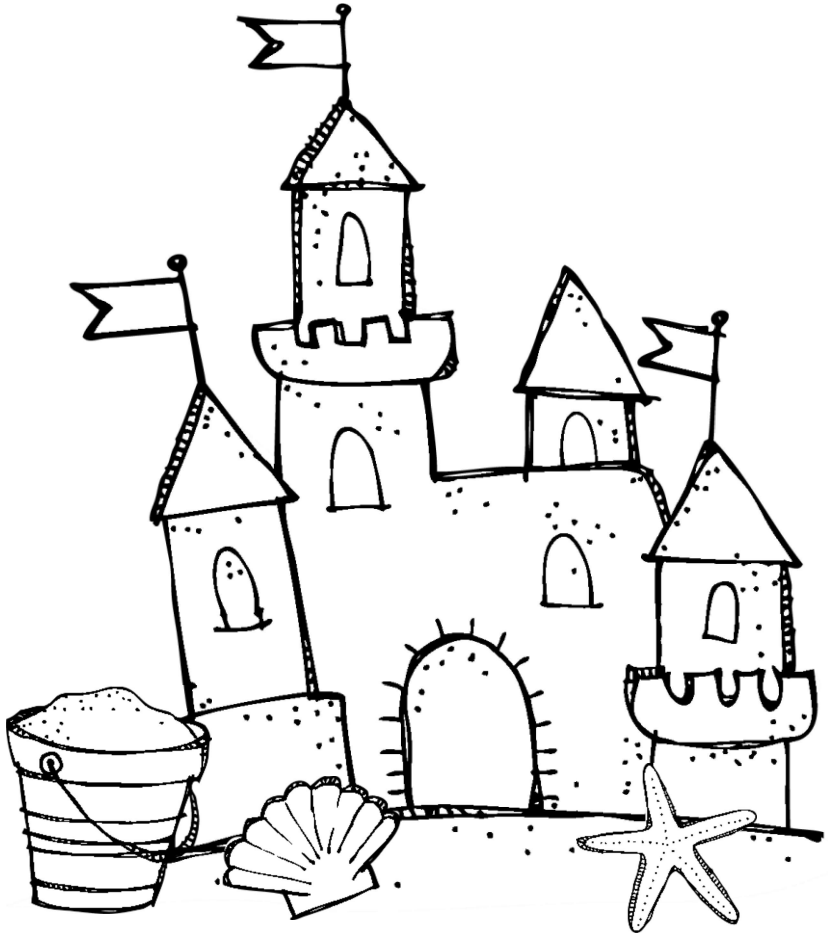

By: _____

Halle brought 11 popsicles to the beach. She went swimming and went she returned 4 of the popsicles had melted! How many were left?

Show your work:

Show the number sentence:

Halle brought 11 popsicles to the beach. She went swimming and went she returned 4 of the popsicles had melted! How many were left?

Show your work:

Show the number sentence:

18 kids were swimming in the pool. 9 got out to dry off. How many were still swimming in the pool?

Show your work:

Show the number sentence:

18 kids were swimming in the pool. 9 got out to dry off. How many were still swimming in the pool?

Show your work:

Show the number sentence:

My mom and I got to the beach at 4pm. We stayed for 2 and a half hours. What time did we leave?

Show your work:

Draw the time on the clock:

My mom and I got to the beach at 4pm. We stayed for 2 and a half hours. What time did we leave?

Show your work:

Draw the time on the clock:

70 first graders waited in line for the roller coaster. 20 students went on the roller coaster. How many students were still in line?

Show your work:

Show the number sentence:

70 first graders waited in line for the roller coaster. 20 students went on the roller coaster. How many students were still in line?

Show your work:

Show the number sentence:

Tristan received 3 boxes of candy.
Each box had 12 pieces of candy in it.
How much candy did he get in all?

Show your work:

Show the number sentence:

Tristan received 3 boxes of candy.
Each box had 12 pieces of candy in it.
How much candy did he get in all?

Show your work:

Show the number sentence:

Jose had built a sandcastle that was 7 feet tall. Hank built a sandcastle that was 4 feet tall. Who built the taller sandcastle? How much taller was it?

Show your work:

Show the number sentence:

Jose had built a sandcastle that was 7 feet tall. Hank built a sandcastle that was 4 feet tall. Who built the taller sandcastle? How much taller was it?

Show your work:

Show the number sentence:

Sally collected 64 white seashells and 31 blue seashells. How many seashells did she collect in all?

Show your work:

Show the number sentence:

Sally collected 64 white seashells and 31 blue seashells. How many seashells did she collect in all?

Show your work:

Show the number sentence: